Prénom : ..... Date : ……..

9 x 1	**LA MULTIPLICATION** Initiation (01)

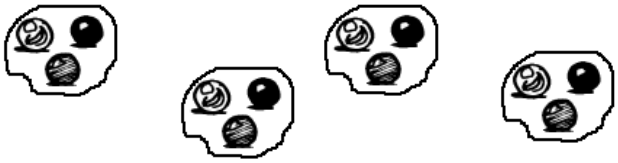

- Combien y a-t-il d'objets ? (Complète suivant l'exemple)

3 + 3 + 3 + 3 =
4 x 3 = 12

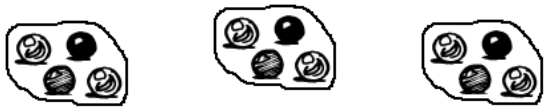

… + … + … =
… x … = ……

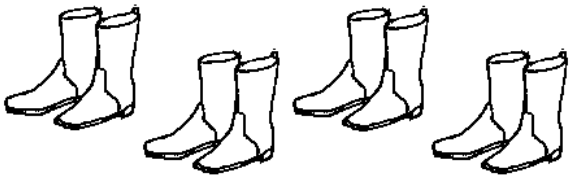

… + … + … + … =
… x … = ……

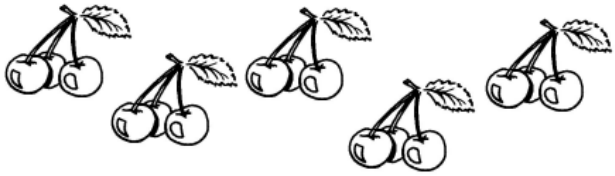

……
……

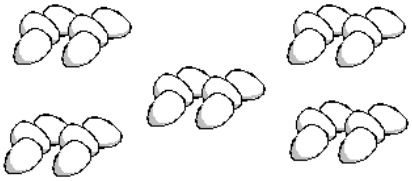

……
……

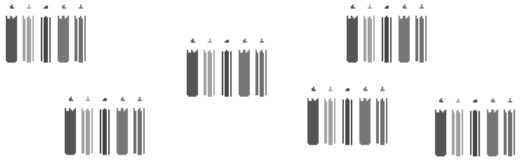

……
……

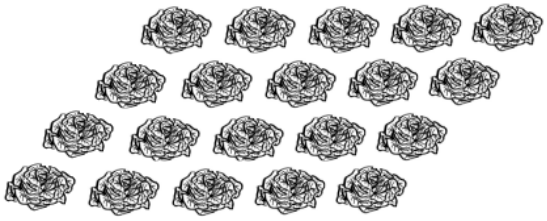

……
……

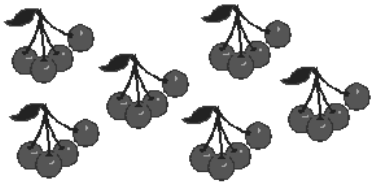

……
……

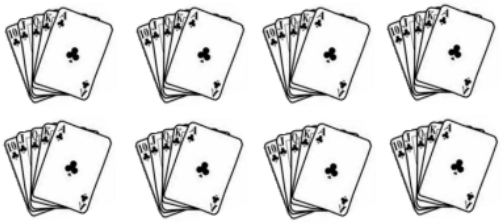

……
……

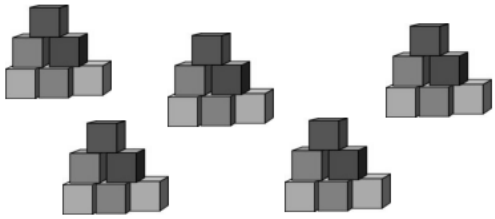

……
……